Name: Class:

Finger addition

Count the fingers, fill in the boxes and complete the additions.

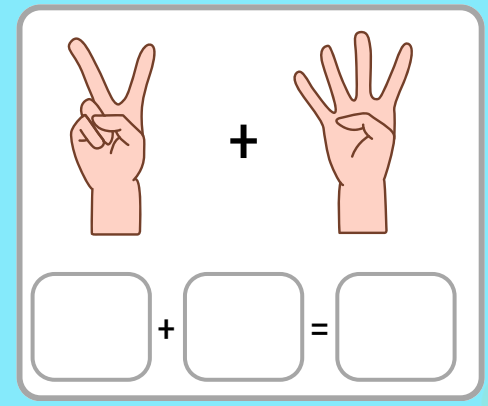

__ + __ = __

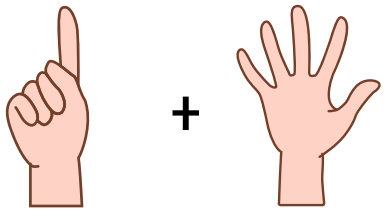

__ + __ = __

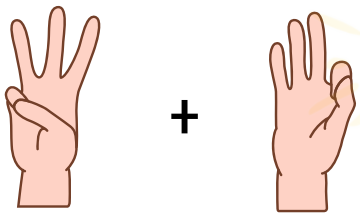

__ + __ = __

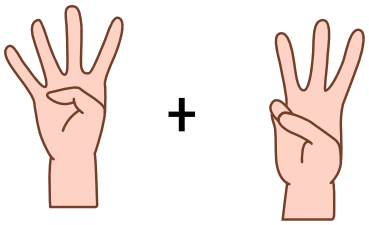

__ + __ = __

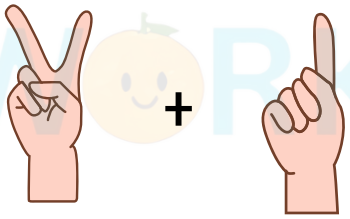

__ + __ = __

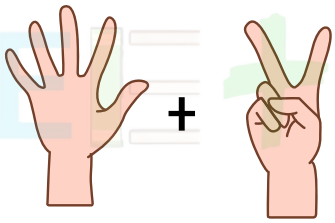

__ + __ = __

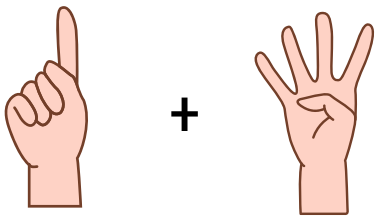

__ + __ = __

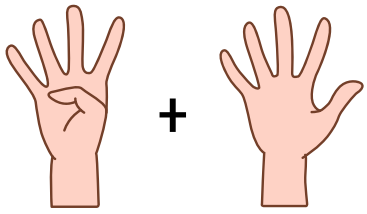

__ + __ = __

© https://brainiacworksheets.com/