Missing Objects

Complete the equation by drawing the missing objects.

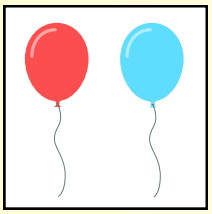 + ☐ = 4

☐ + 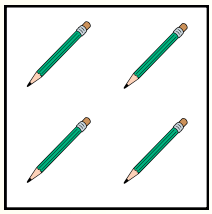 = 7

☐ + 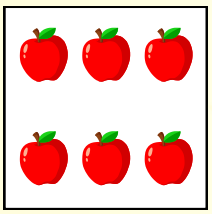 = 10

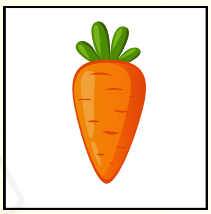 + ☐ = 2

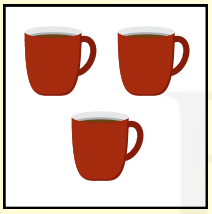 + ☐ = 6

☐ + 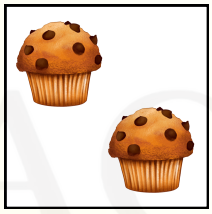 = 5

☐ + 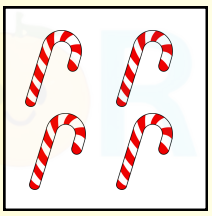 = 9

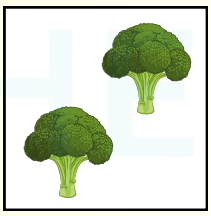 + ☐ = 3

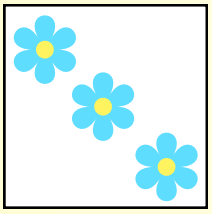 + ☐ = 5

☐ + 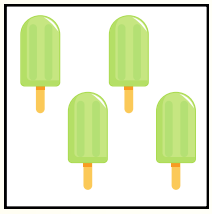 = 6

☐ + 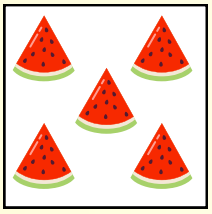 = 8

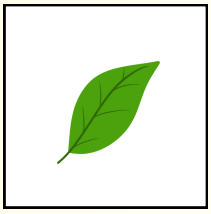 + ☐ = 4

© https://brainiacworksheets.com/